Nutrient Needs

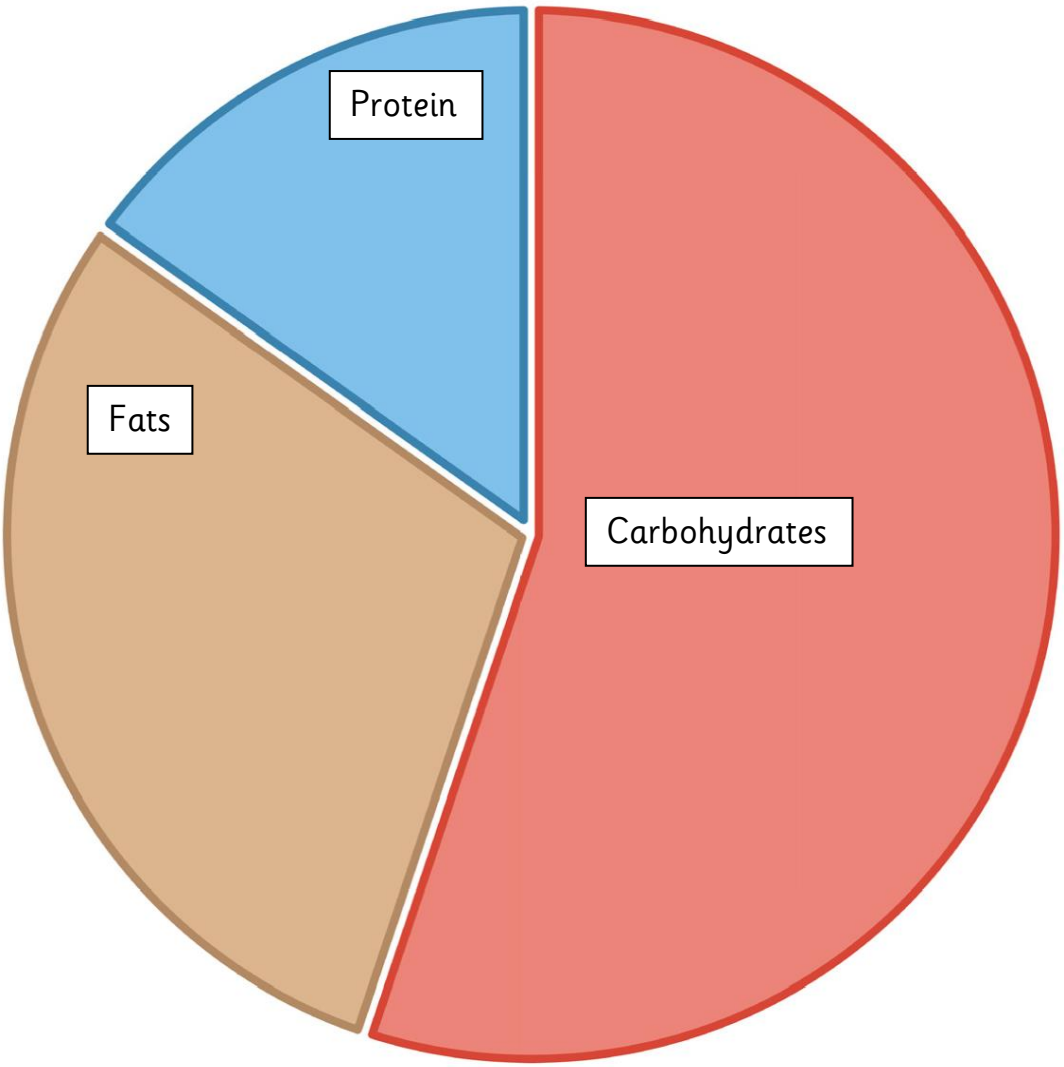

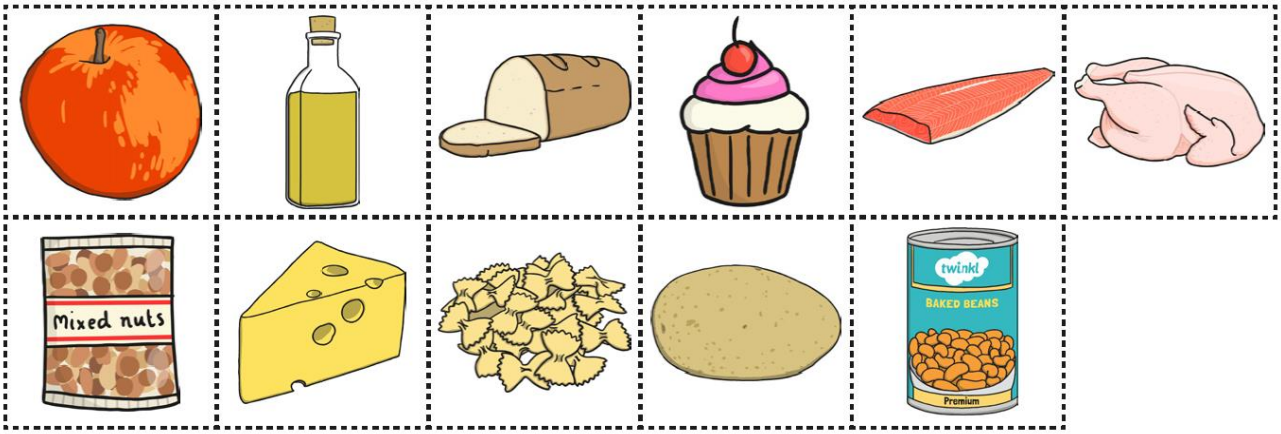

I know the amount of nutrition living things need.

Cut out and sort the foods into the different types of nutrients.

Nutrient Needs

I know and can compare the amount of nutrition living things need.

Compare the pie charts showing the amounts of nutrients needed by a human and a dog. Answer the questions below.

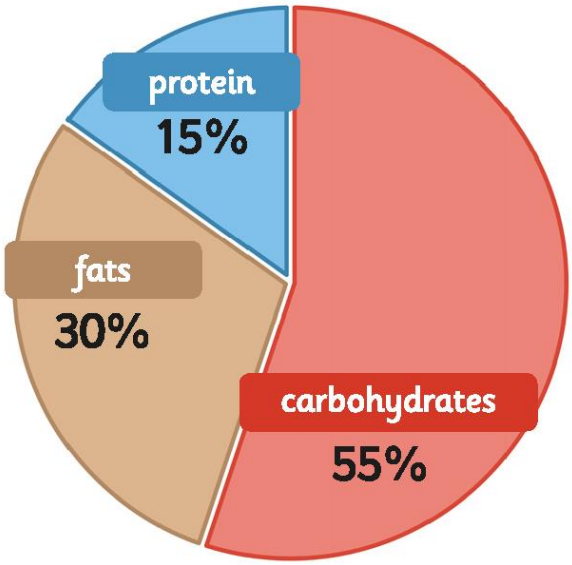

Humans

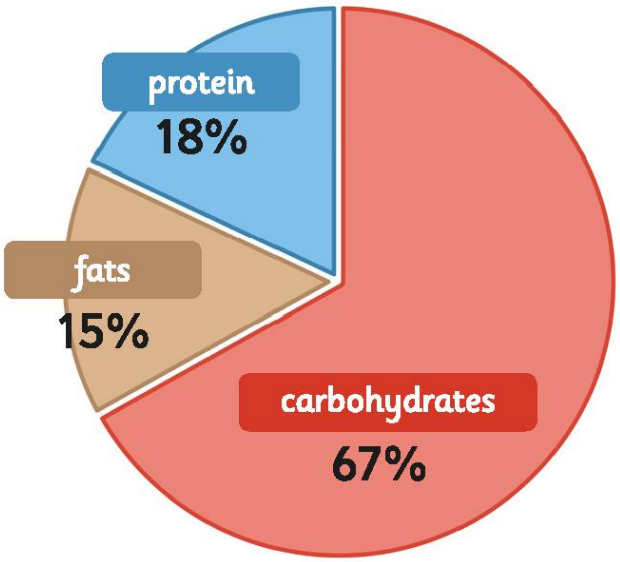

Dogs

1. Who needs 30% fat in their diet? _____
2. Which animal needs the more protein? _____
3. What is the percentage difference between the amount of carbohydrates needed by humans and dogs? _____
4. Name two animals that you think would eat more protein than either a dog or a human: _____ and _____
5. What would happen to a dog if it ate the same amount of nutrients as a human? _____

_____

Nutrient Needs

I know and can compare the amount of nutrition living things need.

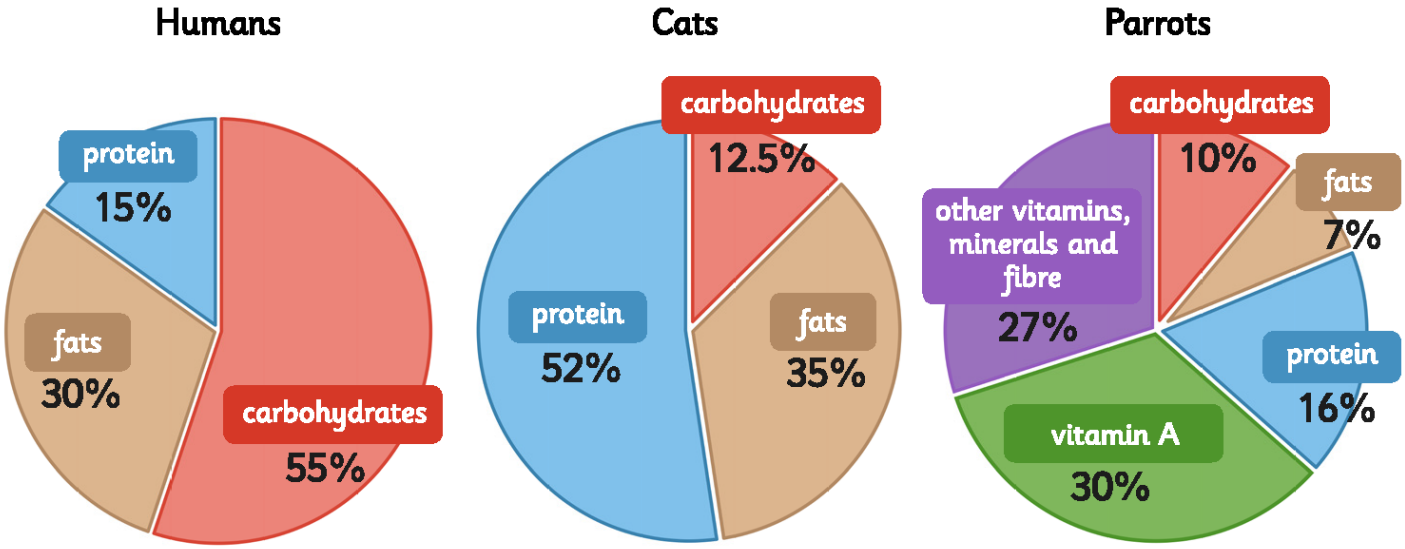

Compare the pie charts showing the amounts of nutrients needed by a human, a cat and a parrot. Answer the questions below.

1. Which animal needs 15% protein in their diet? _____
2. Which animal needs the least carbohydrates? _____
3. What is the percentage difference between the amount of fats needed by humans and parrots? _____
4. Name two animals that you think would eat more protein than a cat: _____ and _____
5. What would happen to a cat if it ate the same amount of nutrients as a human? _____
6. Why do living things eat different amounts of nutrients? _____
7. What animals nutrient needs would you want to investigate? Why? _____